# Number Bonds to 20

Colour in the following sets of twenty circles to show the different number bonds to 20 and then write it as an addition.

a)

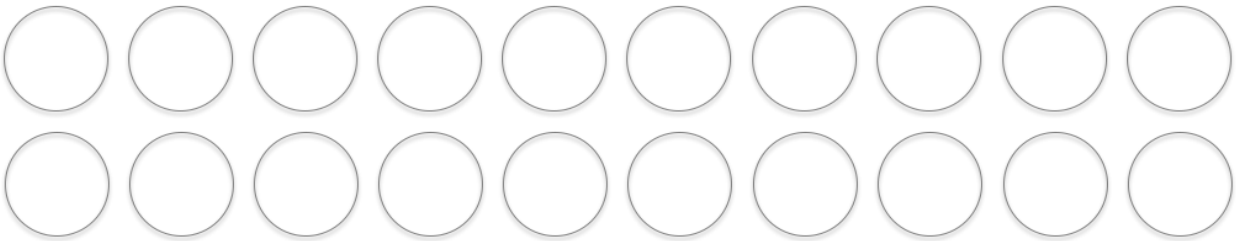

b)

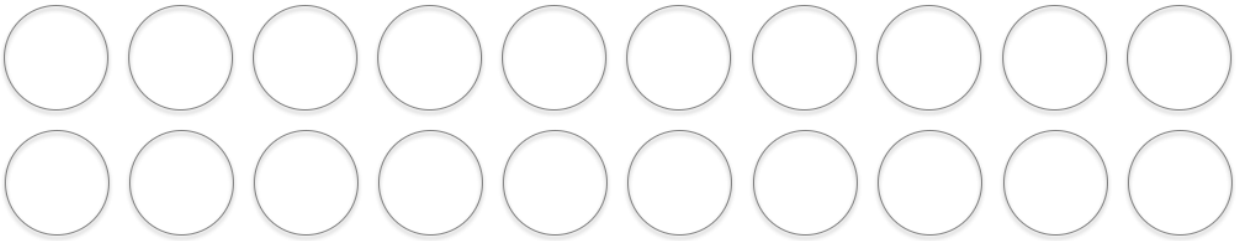

c)

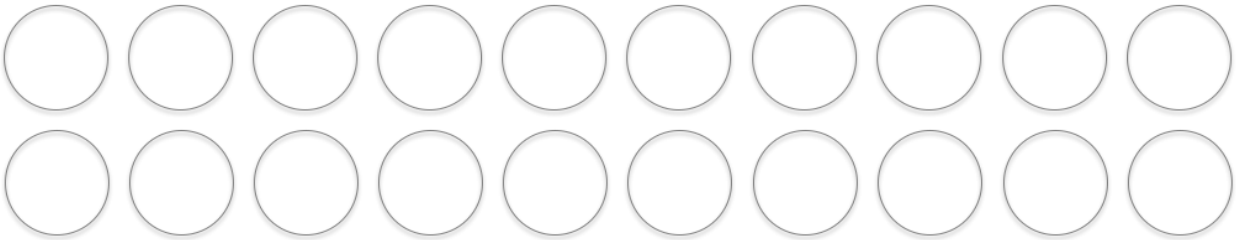

d)

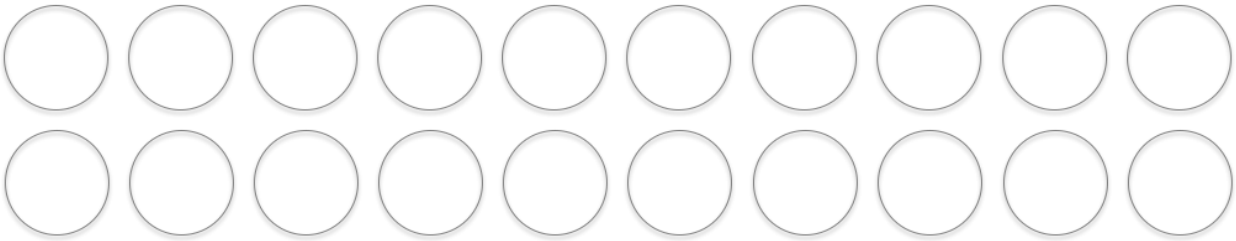

e)

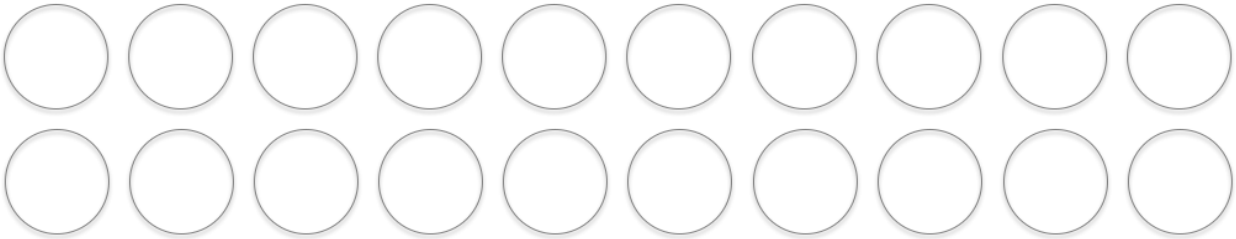

f)

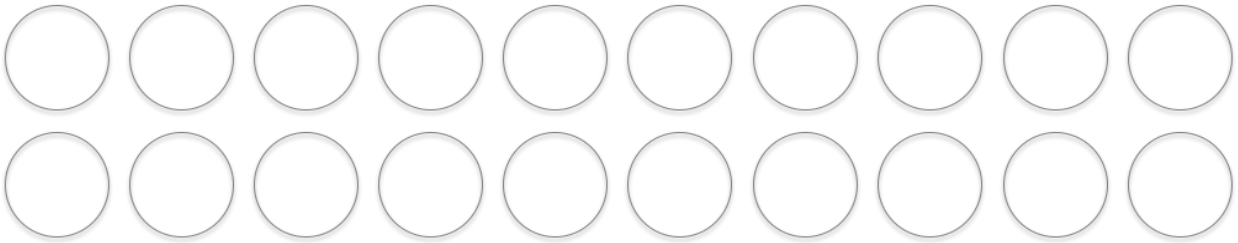

g)

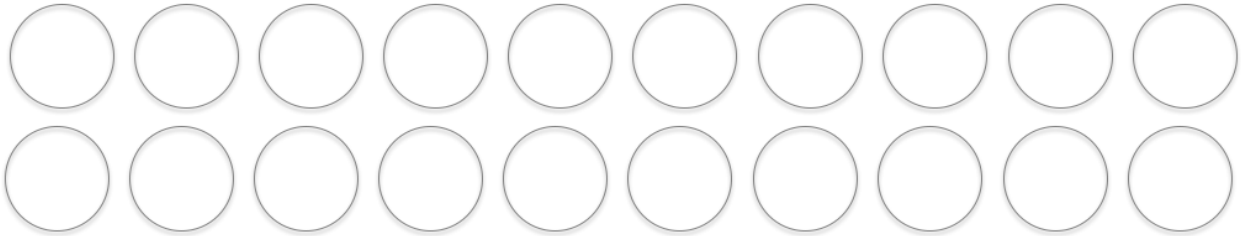

h)

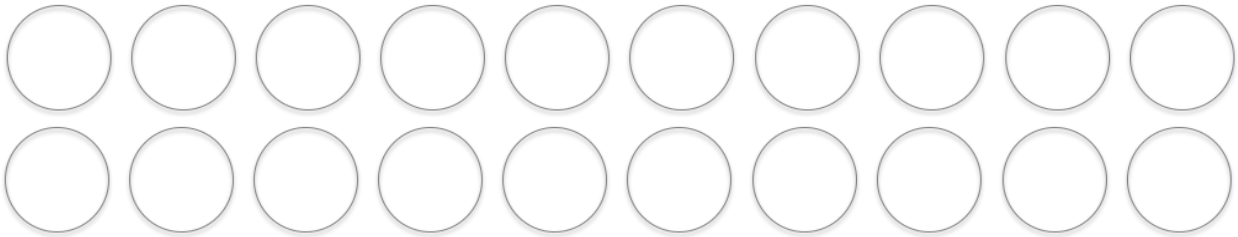

i)

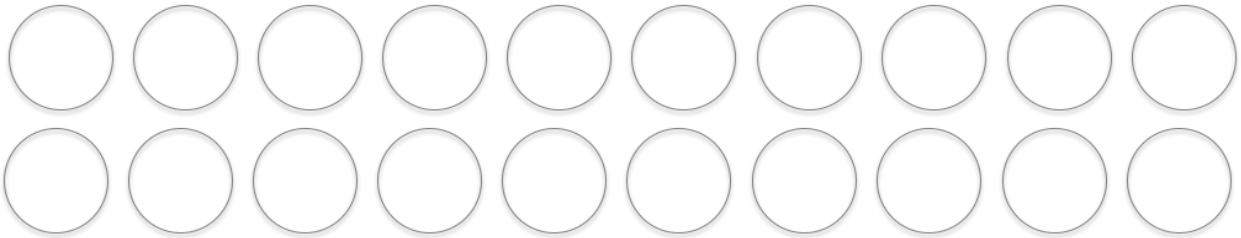

j)

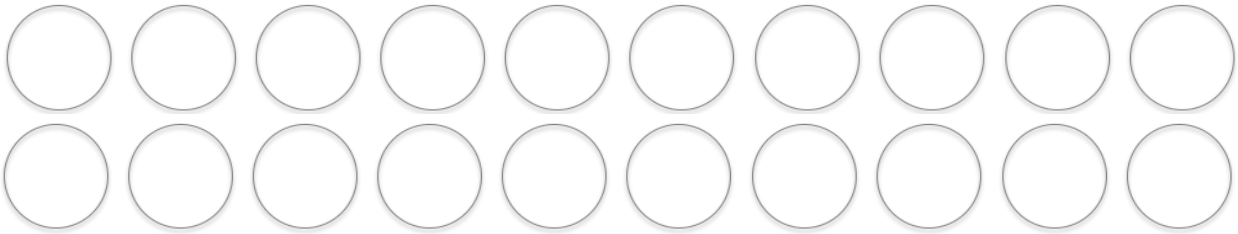